Math Story Problem

Directions: Read the story problems at least two times. Have your child repeat the story problem on his/her own. Then, solve the problem using objects in the box below. Be sure to keep track while you are counting and drawing your objects.

Isaiah had 22 marbles. He gave 14 marbles to Quasir. How many marbles does Isaiah have now?

Math Story Problem

Directions: Read the story problems at least two times. Have your child repeat the story problem on his/her own. Then, solve the problem using objects in the box below. Be sure to keep track while you are counting and drawing your objects.

Jailyn walked 11 blocks. Then she walked 4 more blocks. How many blocks did Jailyn walk?

# Math Story Problem

Directions: Read the story problems at least two times. Have your child repeat the story problem on his/her own. Then, solve the problem using objects in the box below. Be sure to keep track while you are counting and drawing your objects.

**George blew up 10 balloons. Then, he blew up 4 more balloons. How many balloons did George blow up?**

# More or Less

Directions: Look at the two groups of objects. Circle the group of objects that answers the question. first one is done for you.

Which has **Less** ?

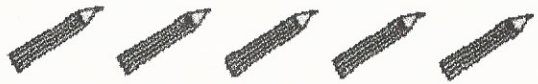

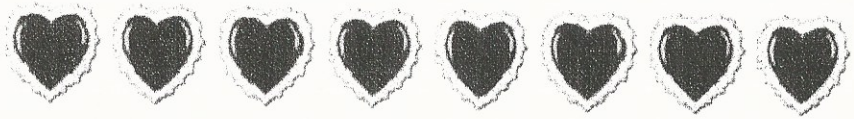

Which has **Less** ?

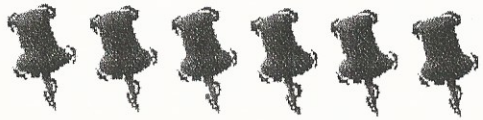

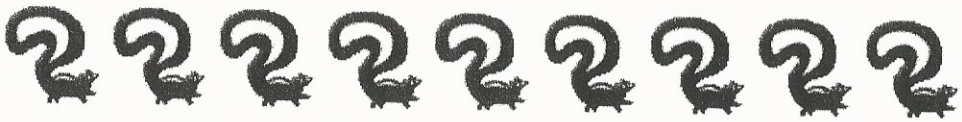

# Math Story Problem

Directions: Read the story problems at least two times. Have your child repeat the story problem on his/her own. Then, solve the problem using objects in the box below. Be sure to keep track while you are counting and drawing your objects.

Alexis had 9 tennis balls. Her dad gave her 3 more tennis balls. How many tennis balls does Alexis have altogether?

# Math Story Problem

Directions: Read the story problems at least two times. Have your child repeat the story problem on his/her own. Then, solve the problem using objects in the box below. Be sure to keep track while you are counting and drawing your objects.

Jaiden had 4 cookies. His uncle gave him 8 more cookies. How many cookies does Jaiden have altogether?

# Math Story Problem

Directions: Read the story problems at least two times. Have your child repeat the story problem on his/her own. Then, solve the problem using objects in the box below. Be sure to keep track while you are counting and drawing your objects.

Elijah had 6 race cars. His grandma gave him 5 more race cars. How many race cars does Elijah have altogether?

1.

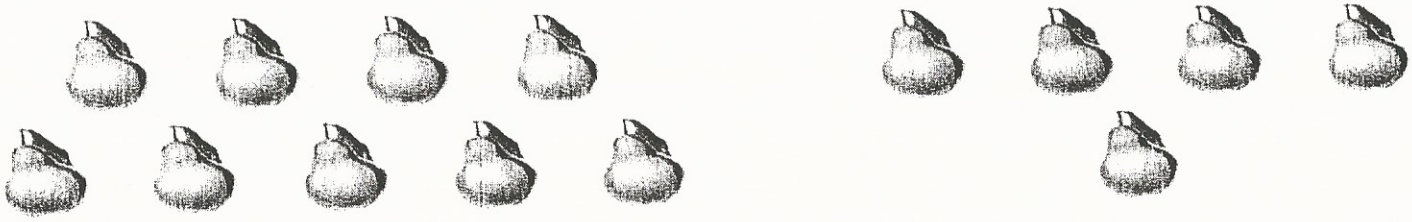

_____ + _____ = _____

2.

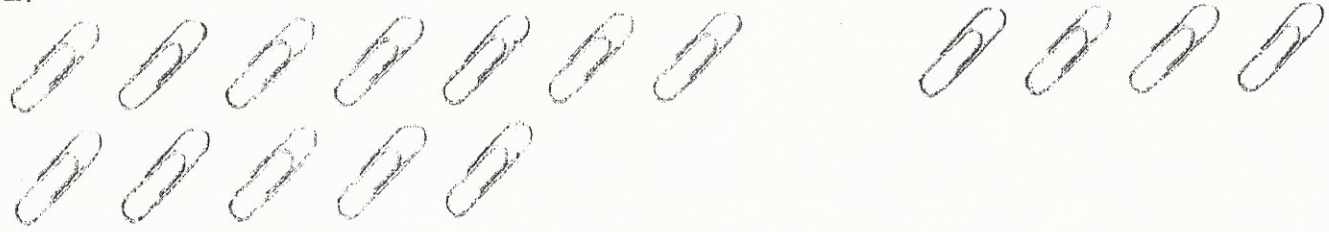

_____ + _____ = _____

# Math Story Problem

Directions: Read the story problems at least two times. Have your child repeat the story problem on his/her own. Then, solve the problem using objects in the box below. Be sure to keep track while you are counting and drawing your objects.

**Maxmillion ate 15 hot dogs. Then, he ate 2 more hot dogs. How many hot dogs did Maxmillion eat altogether?**

1.

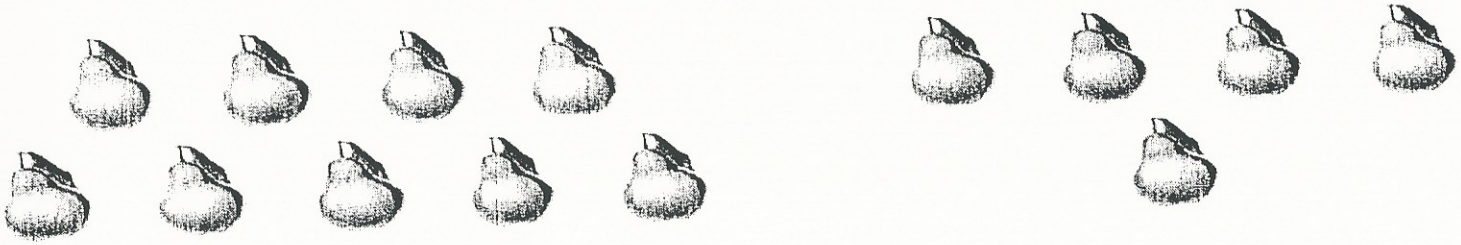

_____ + _____ = _____

2.

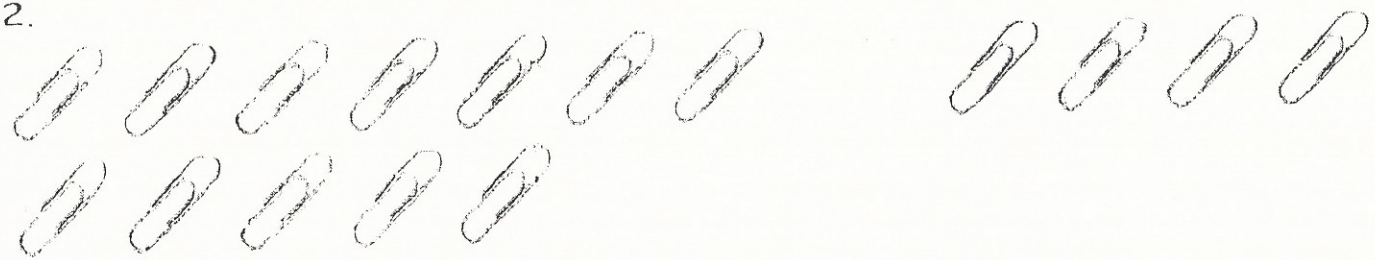

_____ + _____ = _____

3.

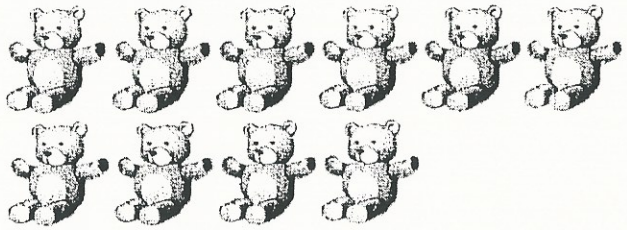

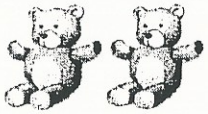

_____ + _____ = _____

4.

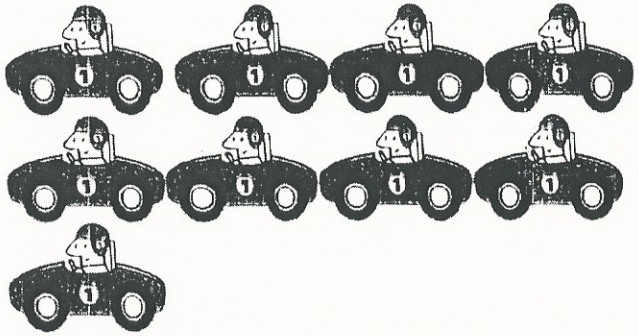

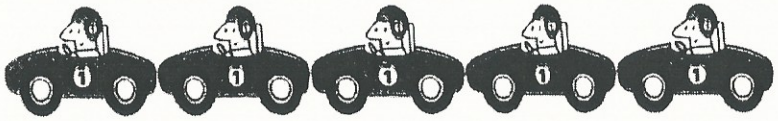

_____ + _____ = _____

# Math Story Problem

Directions: Read the story problems at least two times. Have your child repeat the story problem on his/her own. Then, solve the problem using objects in the box below. Be sure to keep track while you are counting and drawing your objects.

**George blew up 10 balloons. Then, he blew up 4 more balloons. How many balloons did George blow up?**

3.

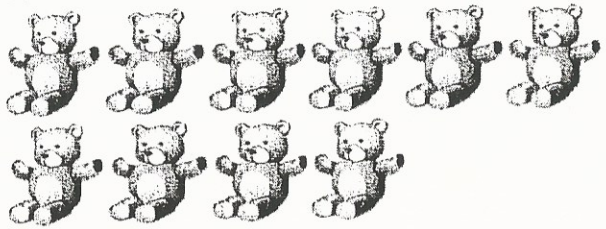

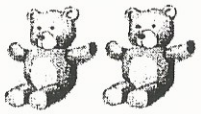

_____ + _____ = _____

4.

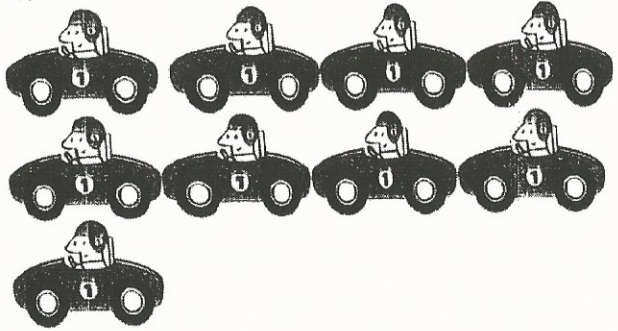

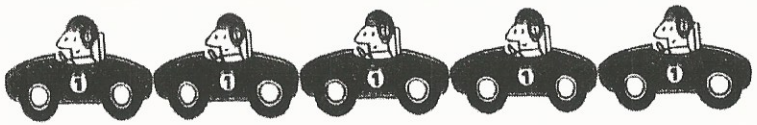

_____ + _____ = _____